JK Chrome

JK Chrome | Employment Portal

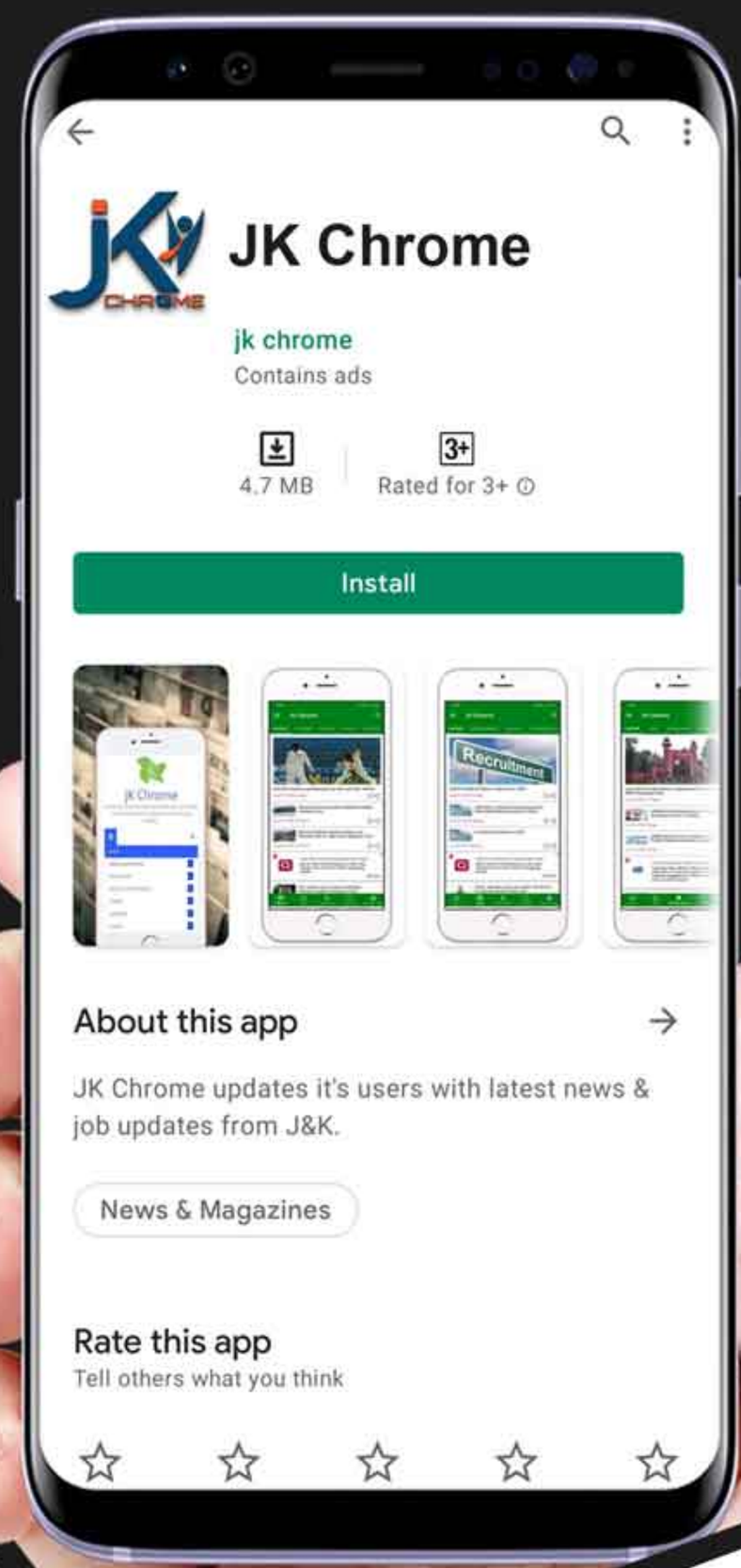

Rated No.1 Job Application of India

Sarkari Naukri
Private Jobs
Employment News
Study Material
Notifications

JOBS

NOTIFICATIONS

G.K

STUDY MATERIAL

GET IT ON Google play

JK Chrome
jk chrome
Contains ads

Click here to DOWNLOAD

www.jkchrome.com | Email : contact@jkchrome.com

SSC GD

Reasoning

1. **Select the option that is related to the fourth number in the same way as the first number is related to the second number and the fifth number is related to the sixth number.**
   26 : 6 :: ? : 11 :: 37 : 7

A 101

B 122

C 82

D 145

Answer: A

2. **Eight girls, K, L, M, N, O, P, Q and R, are sitting in two lines, with four girls in each line. Both the lines are facing the same direction. One line is behind the other line. K is at a corner and to the immediate left of P. O is to the immediate left of M. Two persons are sitting between K and R. L is just behind P. O is between L and M. N is not in the front line. Who is sitting between P and R?**

A Q

B M

C L

D N

Answer: A

3. **Select the correct option that indicates the arrangement of the given words in the order in which they appear in an English dictionary.**
   1. Patent
   2. Patient
   3. Patience
   4. Paternalism

A 1, 4, 2, 3, 5

B 5, 4, 1, 3, 2

C 5, 1, 4, 3, 2

D 5, 1, 2, 3, 4

Answer: C

4. **Four letter-clusters have been given, out of which three are alike in some manner and one is different. Select the letter-cluster that is different.**

A DSE

B MMV

www.jkchrome.com

C LPU

D AMU

Answer: B

5.

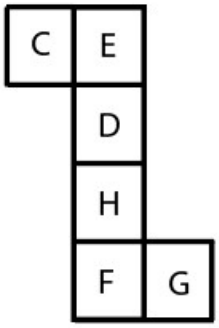

A cube is made by folding the given sheer. In the cube so formed, which pair of letters will be on the opposite faces?

A E and D

B E and H

C C and F

D C and H

Answer: B

6. **Six friends, A, B, C, D, E and F, are sitting around a circular table facing the centre. D is third to the right of B. F is to the immediate right of D. C is between D and E. Who is sitting between B and F?**

A C

B E

C D

D A

Answer: D

7. **Select the combination of letters that when sequentially placed in the blanks of the given series will complete the series.**
K U _ _ N K _ Q P _ _ U _ P N

A QPUNKQ

B QPUNQK

C QQPUNK

D QUPQNK

Answer: A

8. **Study the given pattern carefully and select the number that can replace the question mark (?) in it.**
   26 19 12
   32 ? 16
   23 20 17

A 24

B 15

C 32

D 28

Answer: A

9. **When twice of a number added to 3 is multiplied by 5 and added to the number itself, it gives 158. What is the square of that number?**

A 225

B 289

C 169

D 121

Answer: C

10.

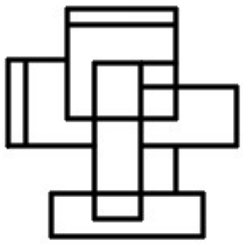

Select the option tat is embedded in the given figure (rotation is NOT allowed).

A 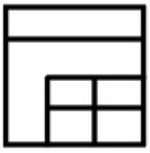

B 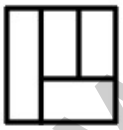

C 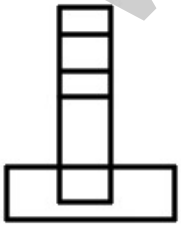

www.jkchrome.com

D 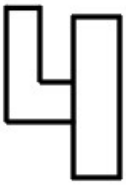

Answer: D

11. **Select the letter-cluster from among the given options that can replace the question mark (?) in the following series.**
NKY, LHU, JEQ, ?, FYI

A HBM

B HCN

C GAO

D IBN

Answer: A

12.

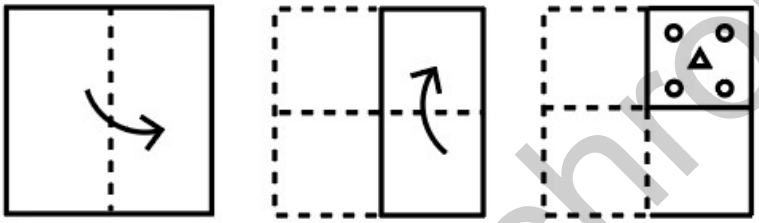

The sequence of folding a piece of paper and the manner in which the folded paper has been cut is shown in the following figures. How would this paper look when unfolded?

A 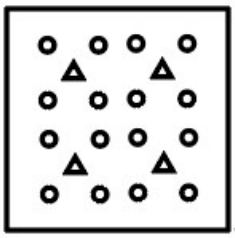

B 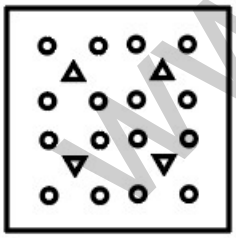

C 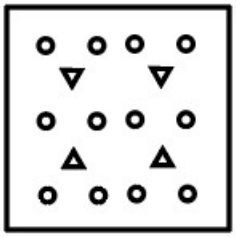

www.jkchrome.com

D 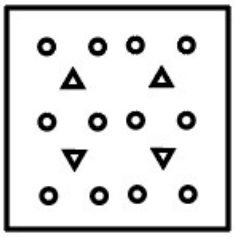

Answer: B

13. **In a certain code language, 'GLARE' is written as '201526922', 'DUST' is written as '23687'. How will 'HYPER' be written in that language?**

A 19221219

B 19211229

C 19121229

D 19122129

Answer: B

14. **Select the number from among the given options that can replace the question mark (?) in the following series.**
7, 16, 41, ?, 171, 292

A 100

B 97

C 90

D 81

Answer: C

15. **Select tbe Venn diagram that best represents the relationship between the fo llowing classes.**
Mothers, Daughters, Females

A 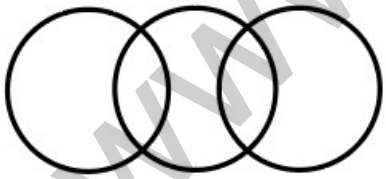

B 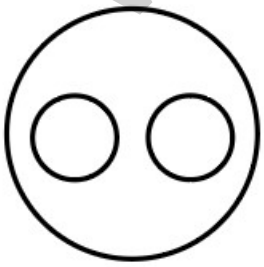

C 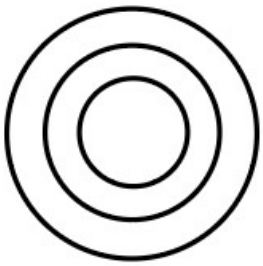

D 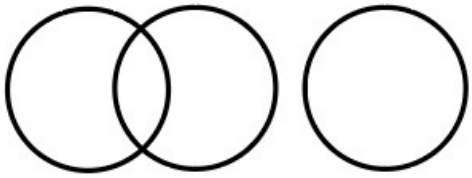

Answer: C

16. **In a certain code language, LOTUS is written as NMVSU. How will TULIP be written in that language?**

A UVMJQ

B VSNGR

C UTMHQ

D VWNKR

Answer: B

17. **'Medicines' is related to 'Pharmacy' in the same way as 'Historical objects' is related to '_____'.**

A Culture

B Industry

C Museum

D Architecture

Answer: C

18. **Read the given statements and conclusions carefully. Assuming that the information given in the statements is true, even if it appears to be at variance with commonly known facts, decide which of the given conclusions logically follow(s) from the statements.**

Statements:
Some roses are pansies.
Some lilies are pansies.
All roses are daisies.

Conclusions:
I. Some roses are lilies.
II. All pansies are daisies.

A Both conclusions I and II follow

B Only conclusion I follows

C Only conclusion II follows

www.jkchrome.com

D Neither conclusion I nor II follows

Answer: D

19. **In a certain code language, 'TONIC' is written as 'UPOJDB', and 'PRINT' is written as 'QSJOUS'. How will 'SUPER' be written in that language?**

A TVQFST

B TVFQSQ

C TUQSQF

D TVQFSQ

Answer: D

20. **Which two numbers should be interchanged to make the given equation correct?**
4 + 35 × 7 - 81 ÷ 9 = 321

A 45 and 35

B 45 and 7

C 7 and 9

D 45 and 81

Answer: D

21.

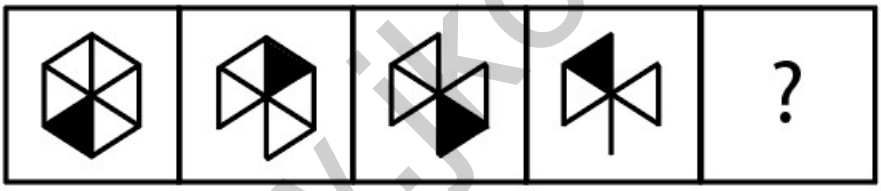

Select the figure from among the given options that can replace the question mark(?) in the following series.

A 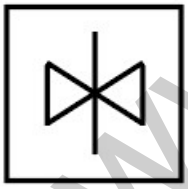

B 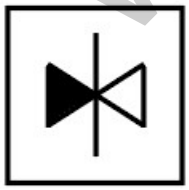

C 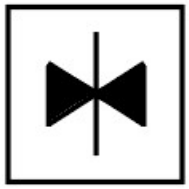

www.jkchrome.com

D 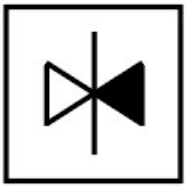

Answer: D

22. **Pointing to a photograph of a boy, Aditya said, "He is the only son of my mother-inlaw's only daughter." How is the boy related to Aditya?**

A Nephew

B Brother-in-law

C Son

D Father-in-law

Answer: C

23. **Select the number from among the given options that can replace the question mark (?) in the following series.**
11, 33, 13, 39, 17, ?

A 51

B 41

C 57

D 19

Answer: A

24.

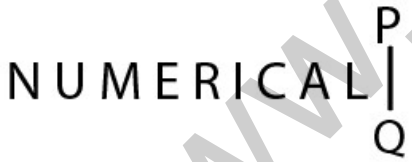

Select the correct mirror image of the given combination when the mirror is placed at 'PQ'.

A 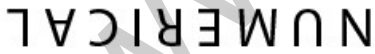

B 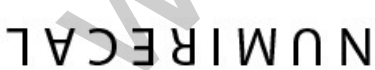

C 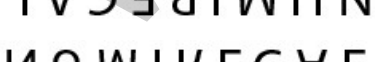

D 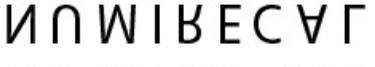

Answer: A

25. **Select the option that is related to the third letter-cluster in the same way as the second letter-cluster is related to the first letter-cluster.**
BGL : HNT :: EIM : ?

www.jkchrome.com

A ILN

B JLP

C KPU

D QTX

Answer: C

General knowledge

26. **Aurangzeb had depleted the military and financial resources of his empire by fighting a long war in _____.**

A Hyderabad

B Awadh

C Bengal

D the Deccan

Answer: D

27. **Project Snow Leopard was launched in India in _____.**

A 2014

B 2012

C 2009

D 2006

Answer: C

28. **Which among the following states does NOT come under the catchment area of River Yamuna?**

A Punjab

B Uttarakhand

C Himachal Pradesh

D Rajasthan

Answer: A

29. **Heptathlete Swapna Barman hails from the state of _____.**

A Mizoram

B Odisha

C Nagaland

D West Bengal

Answer: D

30. **How many Indian beaches were awarded the prestigious 'Blue Flag certification' by an international jury in October 2020?**

A Six

B Five

C Eight

D Seven

Answer: C

31. **On 1st December 2020, which of the following states launched the scheme 'Orunodoi'?**

A Himachal Pradesh

B Sikkim

C Assam

D West Bengal

Answer: C

32. **Which of the following is a primary constituent of pearl?**

A Calcium carbonate

B Calcium sulfate

C Sodium bicarbonate

D Magnesium Peroxide

Answer: A

33. **The Hazarduari Palace is located in _____.**

A Bikaner

B Murshidabad

C Mysuru

D Jodhpur

Answer: B

www.jkchrome.com

34. **Which of the following newspapers was started by Raja Ram Mohan Roy?**

A Amrita Bazar Patrika

B Karmayogin

C Ananda Bazar Patr ka

D Sambad Kaumudi

Answer: D

35. **Which among the following was the first state in the country to fix floor prices of vegetables, with effect from 1 November 2020?**

A Kerala

B Odisha

C Tamil Nadu

D Telangana

Answer: A

36. **_____ near Allahabad had a sophisticated water harvesting system that channelled the flood water of the river Ganga, even in ancient times.**

A Lahuradewa

B Kaushambi (Kosambi)

C Sringaverapura

D Jhusi (Jhunsi)

Answer: C

37. **The play 'Abhijnana Shakuntalam' by Kalidasa is a love story between Shakuntala and King _____.**

A Dushasana

B Dasharatha

C Dhritarashtra

D Dushyanta

Answer: D

38. **Sorters in the Wool industry sometimes get infected by a bacterium called _____, which causes a fatal blood disease called 'Sorter's Disease'.**

A acetobacter pasteurianus

B anthrax

www.jkchrome.com

C edwardsiella

D melittangium boletus

Answer: B

39. **Article 368 of the Constitution of India is related to:**

A agricultural procedures

B parliament

C centre state relations

D constitutional amendment

Answer: D

40. **In which year will India host the Women's Asian Cup in football?**

A 2021

B 2024

C 2023

D 2022

Answer: D

41. **The centre of the white portion of the National Flag of India is adorned by a navy-blue Ashoka Chakra, a wheel with _____ spokes.**

A 22

B 24

C 20

D 30

Answer: A

42. **Which of the following programmes was launched during Union Budget 2020-21 for the nutrition of children and pregnant women?**

A Poshan Sang

B Poshan Gyan

C Poshan Abhiyaan

D Poshan Adhikar

Answer: C

www.jkchrome.com

43. **The expected returns to farmers over their cost of production are estimated to be highest in case of _____ at 85% as compared to other mandated Kharif crops for marketing season 2021-22 (as announced by the Cabinet Committee on Economic Affairs in June 2021).**

A Bajra

B Tur (Arhar)

C Moong

D Urad

Answer: A

44. **Who among the following is the author of the book 'The Third Pillar: How Markets and The State Leave the Community Behind'?**

A Raghuram Rajan

B Ruchir Sharma

C Jairam Ramesh

D P Chidambaram

Answer: A

45. **The Khalji and Tughluq rulers had appointed military commanders as governors of territories. These lands were called:**

A samanta

B muqti

C iqtadar

D iqta

Answer: D

46. **Who among the following was elected as the first President of Hockey India from north-east India in November 2020?**

A Gyanendro Ningombam

B Chinglensana Singh

C Kothajit Singh

D Mohd Mushtaque Ahmad

Answer: A

47. **Tea and Coffee are grown in _____ soil.**

A laterite

B alluvial

C black

www.jkchrome.com

D arid

Answer: A

48. **As per the Economic Survey of India 2020-2021, which state is NOT showing gain in its forest cover?**

A Karnataka

B Andhra Pradesh

C Arunachal Pradesh

D Kerala

Answer: C

49. **Krishnadevaraya, who reigned over Vijayanagar from 1509 to 1529, belonged to the:**

A Saluva dynasty

B Tuluva dynasty

C Sangama dynasty

D Aravidu dynasty

Answer: B

50. **Which Article of the Constitution of India provides Fundamental Duties?**

A Article 18

B Article 81

C Article 51A

D Article 21A

Answer: C

www.jkchrome.com

Quantitative Ability

51. **The cost price of z21 aiticles is equal to the selling price of 15 articles. Find the gain or loss percentage.**

A 23% loss

B $22\frac{1}{7}\%$

C 15% loss

D 40% gain

Answer: D

52. **What is the smn of the digits of the least number which when divided by 12, 16 and 20 leaves the same remainder 6 in each case and it is divisible by 9?**

A 14

B 18

C 12

D 16

Answer: B

53. **A shopkeeper bought an item for ₹4,500 and sold it at a loss of 5%. From this money, he bought another item and sold it at a profit of 10%. What is his overall profit?**

A ₹ 280.50

B ₹ 202.50

C ₹ 210

D ₹ 220

Answer: B

54. **Find the value of** $5 \times [6 \times 2\{3 \times 7 \div (5 \times 3)\}]$

A 126

B 84

C 104

D 92

Answer: B

55. **If the simple interest charged for 9 months be 0.12 times the money borrowed, what is the rate percent per year?**

A 15 %

B 18 %

C 16 %

D 12 %

Answer: C

56. **If the ratio of three numbers A, B and C is** $2:3:5$**, and the sum of the squares of these numbers is 3800, then the value of C is:**

A 30

B 40

C 50

D 20

Answer: C

57. **If diagonal of a cube is $\sqrt{108}$ cm, then the volume (in cm^3) of the cube is:**

A 214

B 216

C 228

D 226

Answer: B

58. **The average speed of a train is 180% of the average speed of a car. The car covers a di stance of 990 km in 15 hours. The time taken (in hours) by the train to cover the distance of 891 km is:**

A $9\frac{1}{2}$

B $7\frac{1}{2}$

C $6\frac{1}{2}$

D $5\frac{1}{2}$

Answer: B

59. **A dealer allows his customers a discount of 20% and still gains 20%. If the cost price of an anicle is ₹960, what is its marked price (in ₹)?**

A 1,280

B 1,152

C 1,440

D 1,600

Answer: C

60. **When 'x' is subtracted from each of the numbers 22, 39, 56 and 107, then the resulting numbers, in this order, are in proportional. What is the mean proportional between $(x+3)$ and $(3x-7)$?**

A 8

B 12

C 14

D 10

Answer: A

61. **In a cricket test match, Anuj completed his double century with 15 sixes and 18 fours. What percentage of runs did he make by running between the wickets to complete the double century?**

A 19%

B 22%

C 24.5%

D 16.5%

Answer: A

62. **If two numbers are 12% and 48% of a third number, what percentage is the first number of the second number?**

A 30%

B 20%

C 25%

D 15%

Answer: C

63. **A machine can complete double the work that a man can complete in a given period of time. To complete a work. 10 machines and 5 men take 60 days. If there were 10 men and 5 machines, then the time it would have taken to complete the work is:**

A 90 days

B 84 days

C 68 days

D 75 days

Answer: D

64. **4 men and 4 women can complete a work in 5 days, while 2 men and 5 women can finish it in 6 days. How much time (in days) will be taken by I woman working alone and I man working all by himself to complete the work, respectively?**

A 20 and 36

B 45 and 36

C 36 and 45

D 36 and 20

Answer: B

65. **₹9,500 is divided among three friends A, Band C such that B gets 75% of the amount that A gets and the ratio between A and C's shares is $8:5$, The amount (in ₹) that B gets is:**

A 4,000

www.jkchrome.com

B 3,000

C 6,000

D 2,500

Answer: B

66. **The radius of the base of a solid right circular cylinder is 10.5 cm and its volume is $5197.5cm^3$. What is the total surface area (in cm^2) of the cylinder? (Taken $\pi = \frac{22}{7}$)**

A 1584

B 1683

C 1605

D 1749

Answer: B

67. **The average weight of the students in a class is 56 kg. If five more students whose average weight is 58 kg, join the class, the average weight of the students increases by 0.5 kg. What was the original number of students in the class?**

A 18

B 20

C 25

D 15

Answer: D

68. **The LCM and HCF of two numbers are 1920 and 4, respectively, One of the numbers is 60. Find the other number.**

A 128

B 124

C 88

D 120

Answer: A

69. **The average age of 10 members of a family is 29 years. If the youngest members are twins and each is 5 years old. what was the average age (in years) of the family members at the time of birth of the twins ?**

A 28

B 30

C 31

D 32

Answer: B

www.jkchrome.com

70. **A train, 250 m long, passes a railway platform 200 m long, in 45s with a uniform speed. What is the time (in seconds) taken by the train to pass a man cycling in the direction of the train at a speed of 6 km/h?**

A 30

B 62.5

C 21

D 54

Answer: A

71. **The expression** $5\frac{5}{8} \frac{3}{7}$ **of** $6\frac{7}{11} 9\frac{1}{8} \div \frac{8}{9}\left(2\frac{3}{11} + \frac{13}{22}\right)$ **of** $\frac{9}{5}$ **equals to:**

A $\frac{11}{36}$

B $\frac{5}{36}$

C $\frac{1}{36}$

D $\frac{25}{36}$

Answer: B

72. **By selling an item for ₹3,750 a shopkeeper earned 25% profit. If the item had been sold for ₹300 more, then what would have been the profit percentage of the shopkeeper?**

A 32

B 37.5

C 35

D 36

Answer: C

73. **A shopkeeper marks his goods 40% above their cost price. He sells 60% of the goods at the marked price and the remaining at 65% discount on the marked price. His gain/loss in the whole transaction is:**

A gain, 3.6%

B gain, 9.6%

C loss, 3.6%

D loss, 9.6%

Answer: A

www.jkchrome.com

74. **A sum of ₹I0,000 amounts to ₹13,225 in 2 years at a cenain rate per cent per annum, when the interest is compounded annually. What will be the interest (in ₹) on the same sum for the same time at the same rate, when the interest is compounded 8-monthly?**

A 3,350

B 3,360

C 3,310

D 3,290

Answer: C

75. **A sum of money lent at simple interest amounts to ₹7,920 in 2 years and to ₹11,220 after 5 more years. What is the rate of interest per annum?**

A 10%

B 9.85%

C 12%

D 17.5%

Answer: A

English

76. **Select the most appropriate synonym of the given word.**
SUSTAIN (V)

A Believe

B Weaken

C Suspect

D Support

Answer: D

77. **Select the most appropriate option to fill in the blank.**
Disasters expose the most _____ section of society to grave danger.

A equitable

B sustainable

C vulnerable

D potable

Answer: C

www.jkchrome.com

78. **Select the most appropriate ANTONYM of the given word.**
Just

A Blur

B Fail

C Conclude

D Corrupt

Answer: D

79. **Select the option that can be used as a one-word substitute for the given group of words.**
Sound made by a horse

A Bray

B Bark

C Growl

D Neigh

Answer: D

80. **The following sentence has been split into four segments. Identify the segment that contains a grammatical error.**
Its matter of great concern / for the authorities that / despite all the efforts, / the number of patients is increasing.

A the number of patients is increasing

B despite all the efforts

C for the authorities that

D Its matter of great concern

Answer: D

81. **Select the correctly spelt word.**

A Mathematiks

B Mathematics

C Mathemetics

D Maethematics

Answer: A

82. **Select the most appropriate ANTONYM of the given word.**
Delicious

A Satisfactory

B Sweet

www.jkchrome.com

C Distasteful

D Tasteful

Answer: C

83. **Select the most appropriate option that can substitute the underlined word in the given sentence. If there is no need to substitute it, select 'No substitution required'.**
Despite play very well, we lost the match.

A No substitution required

B Despite of our playing

C Despite playing

D Despite of us playing

Answer: C

84. **Select the option that can be used as a one-word substitute for the given group of words.**
Person who is the natural successor to ancestral property

A Extrovert

B Heretic

C Interlocutor

D Heir

Answer: D

85. **Select the most appropriate option to fill in the blank.**
The ticket gives _____ travel on city buses for as little as ₹100.

A never-ending

B uncontrolled

C infinite

D unlimited

Answer: D

86. **The following sentence has been divided into parts. One of them may contain an error.**
Select the part that contains the error from the given options. If you don't find any error, mark 'No error' as your answer.
Did you knew / that there will be / a pay hike soon?

A a pay hike soon

B No error

www.jkchrome.com

C that there will be

D Did you knew

Answer: D

87. **Select the INCORRECTLY spelt word.**

A Gullible

B Dissimulation

C Magnanemous

D Indecisiveness

Answer: C

88. **Select the most appropriate meaning of the given idiom.**
To spill the beans

A To work very hard

B To give away a secret

C To throw away something important

D To do something very difficult

Answer: A

89. **Select the most appropriate synonym of the given word.**
Sullen

A Dazzling

B Smart

C Bright

D Grim

Answer: D

90. **The following sentence has been split into four segments. Identify the segment that contains a grammatical error.**
The examinations / will be pushed back / so that candidates get additional time / for prepare.

A so that candidates get additional time

B will be pushed back

C The examinations

D for prepare

Answer: D

www.jkchrome.com

91. **Select the most appropriate meaning of the given idiom.**
To take up the gauntlet

A To face failure

B To deny the challenge

C To accept a challenge

D To suffer humiliation

Answer: C

92. **Select the most appropriate option that can substitute the underlined segment in the given sentence. If there is no need to substitute it, select 'No substitution required'.**
This is the garage when I get my car repaired.

A wherever

B where

C No substitution required

D whenever

Answer: A

93. **Select the most appropriate option that can substitute the underlined word in the given sentence. If there is no need to substitute it, select 'No substitution required'.**
Either Sumit or Amit will give their assistance in unloading the goods from the truck.

A his

B No substitution required

C your

D its

Answer: A

94. **Select the most appropriate option to fill in the blank.**
She found herself in an _____ situation and left quickly.

A abstract

B awkward

C obvious

D elegant

Answer: B

www.jkchrome.com

95. **Select the option that can be used as a one-word substitute for the given group of words.**
A solemn promise

A Salute

B Contract

C Pledge

D Tribute

Answer: C

Instructions [96 - 100]

In the fo ow ng passage, some words have been de eted. Read the passage carefu y and se ect the most appropr ate opt on to f n each b ank.

Modern sc ent f c and techno og ca deve opments n the pract ce of med c ne and pub c hea th (1)_____ nurs ng nto new and w der f e ds of act v ty, and ts funct ons have been expanded (2)_____. Therefore, nurs ng s no onger m ted ma n y to act v t es w th n the hosp ta . It has a so become (3)_____ n wh ch prevent on and rehab tat on are a v ta part of ts program. The modern concept of nurs ng cons ders the hosp ta , (4)_____ centra , as on y one of (5)_____ n the commun ty.

96. **Select the most appropriate option to fill in blank no.a:**

A had drawn

B are drawn

C drew

D are drawing

Answer: D

97. **Select the most appropriate option to fill in blank no. b:**

A respectively

B accordingly

C naturally

D consistently

Answer: B

98. **Select the most appropriate option to fill in blank no. c:**

A community services

B the community service

C a community service

D community service

Answer: C

99. **Select the most appropriate option to fill in blank no. 4.**

www.jkchrome.com

A whenever

B however

C wherever

D whatever

Answer: A

100. **Select the most appropriate option to fill in blank no. 5.**

A the many agency

B the many agencies

C many agency

D many agencies

Answer: B

www.jkchrome.com

JK Chrome

JK Chrome | Employment Portal

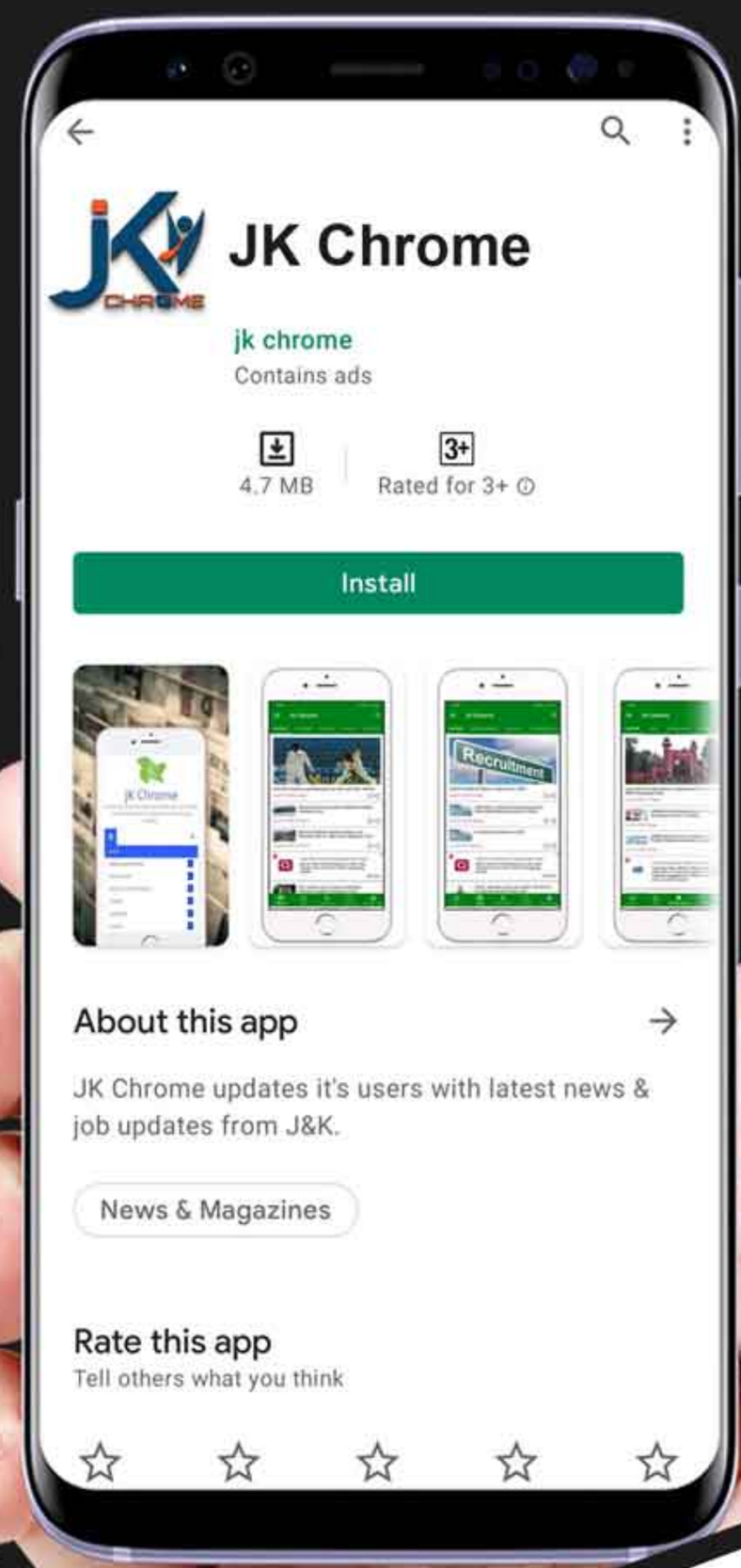

Rated No.1 Job Application of India

Sarkari Naukri
Private Jobs
Employment News
Study Material
Notifications

JOBS

NOTIFICATIONS

G.K

STUDY MATERIAL

GET IT ON Google play

JK Chrome
jk chrome
Contains ads

Click here to DOWNLOAD

www.jkchrome.com | Email : contact@jkchrome.com