NCERT Solution for Class 1 Mathematics

Chapter 8

Numbers from Twenty-one to Fifty

Q1:

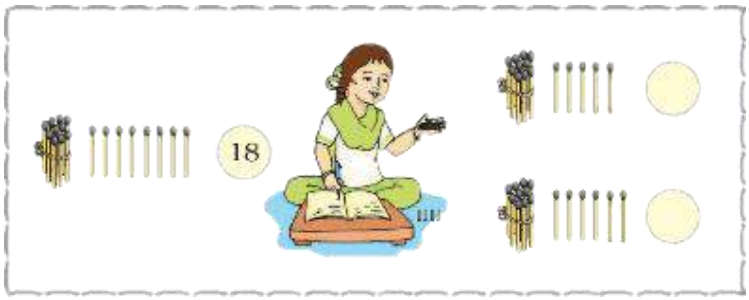

Fill in the blanks

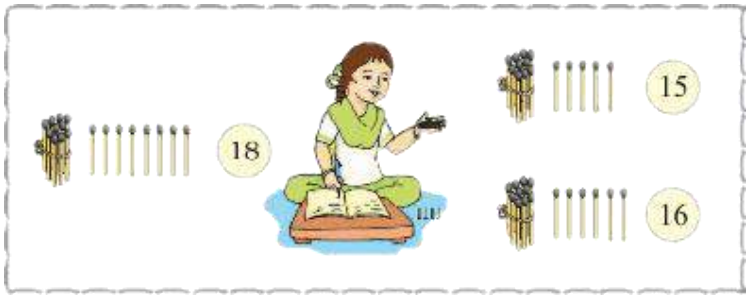

Answer:

Q2:

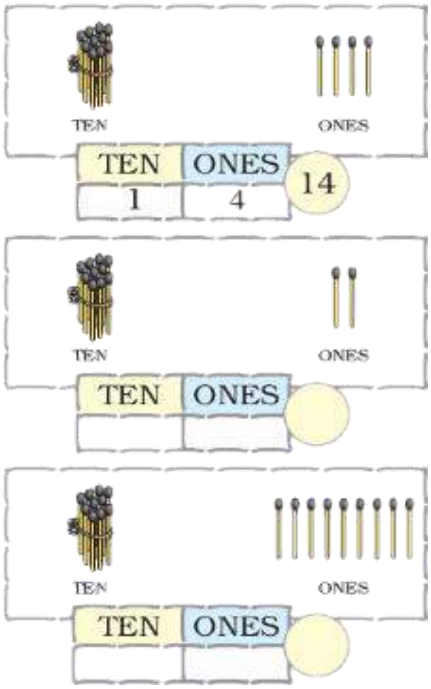

Write the number

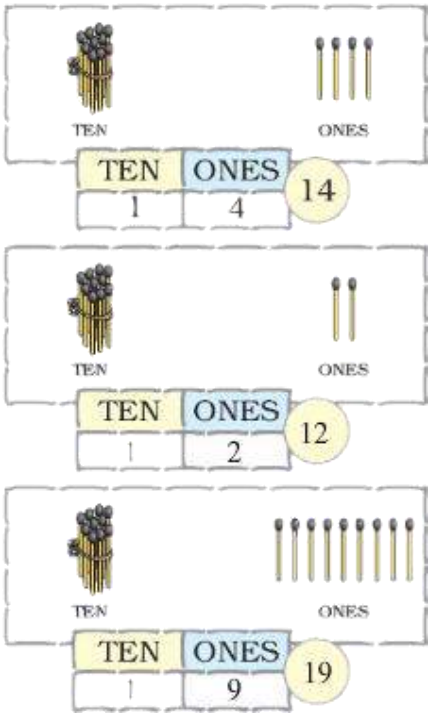

Answer:

Q3:

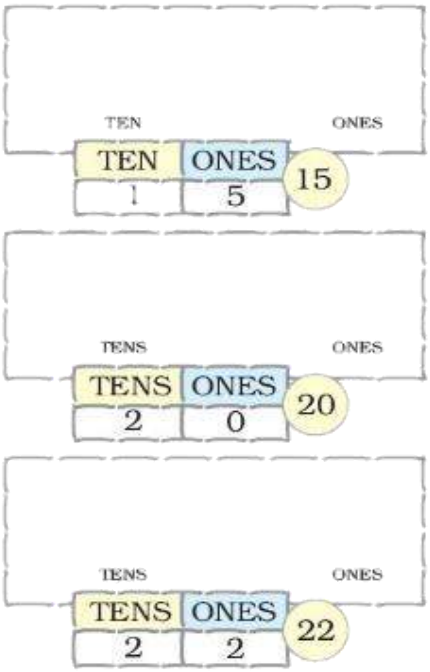

Draw the bundles and ones

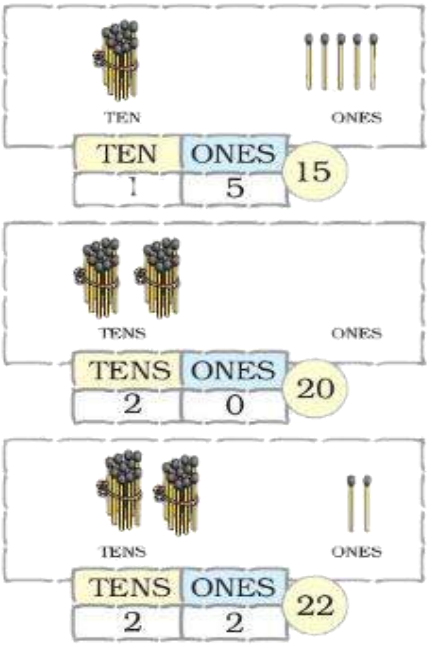

Answer:

Q4:

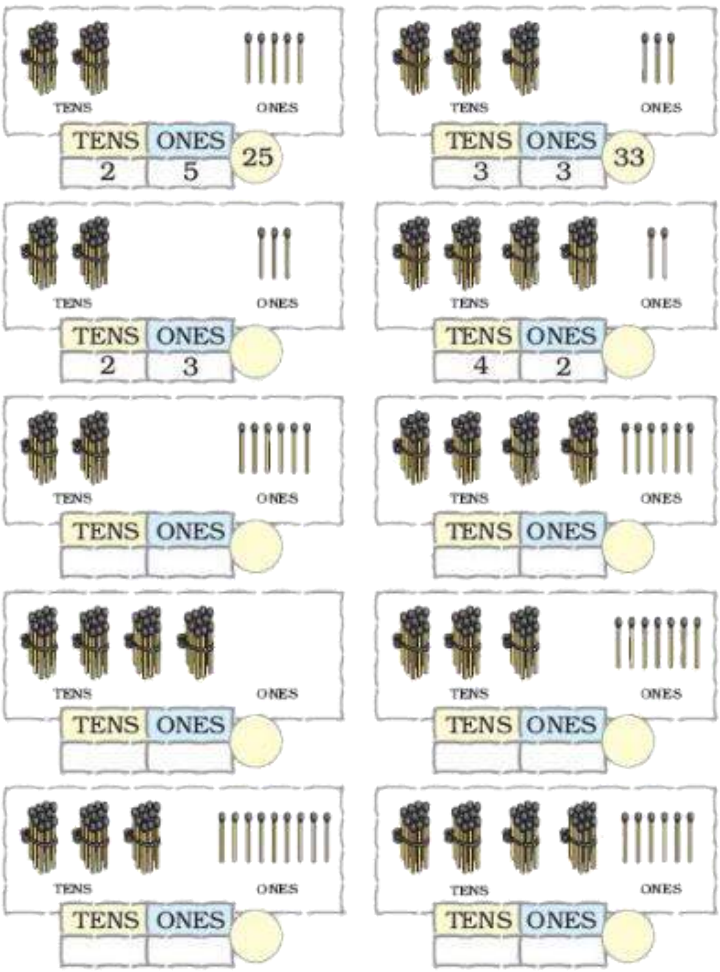

Write the numbers

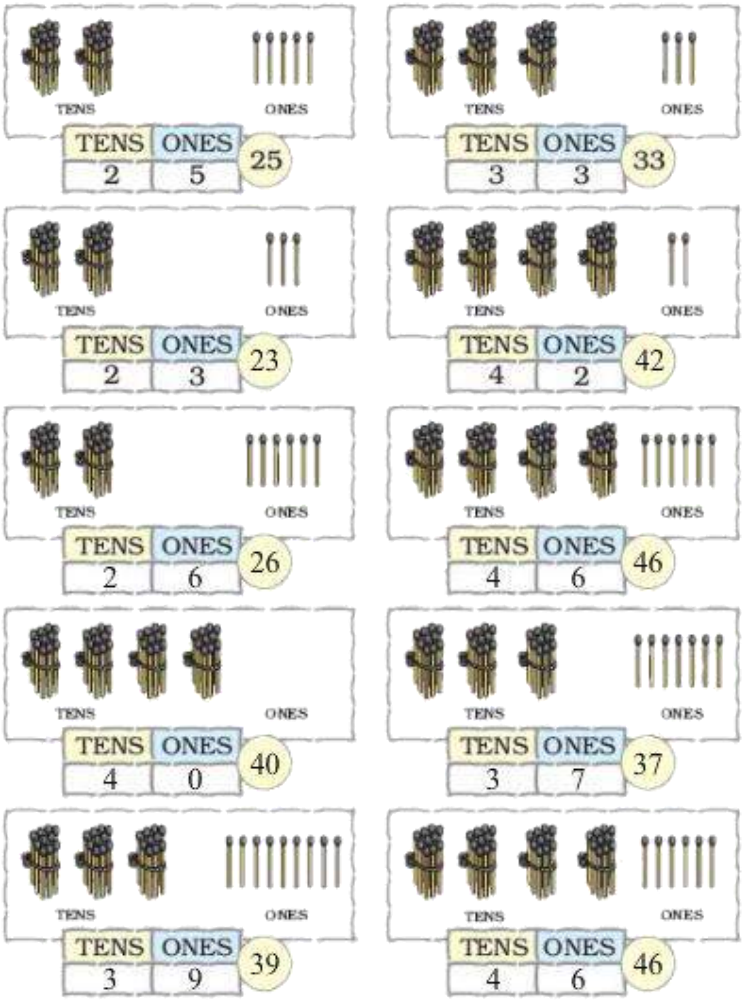

Answer:

TENS ONES
TENS ONES 2 5 25
TENS ONES
TENS ONES 3 3 33
TENS ONES
TENS ONES 2 3 23
TENS ONES
TENS ONES 4 2 42
TENS ONES
TENS ONES 2 6 26
TENS ONES
TENS ONES 4 6 46
TENS ONES
TENS ONES 4 0 40
TENS ONES
TENS ONES 3 7 37
TENS ONES
TENS ONES 3 9 39
TENS ONES
TENS ONES 4 6 46

Q5:

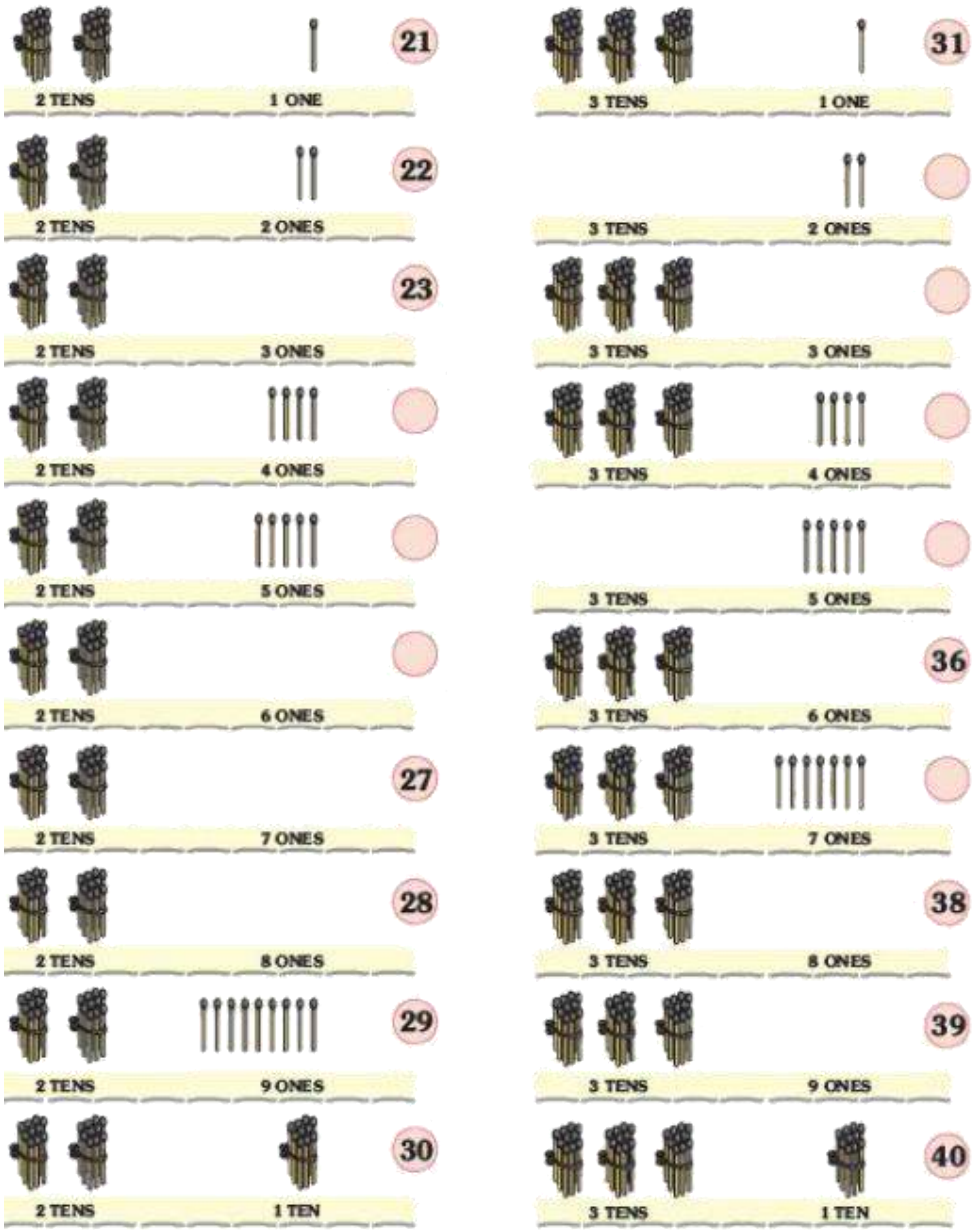

Numbers from 21 to 40

Answer:

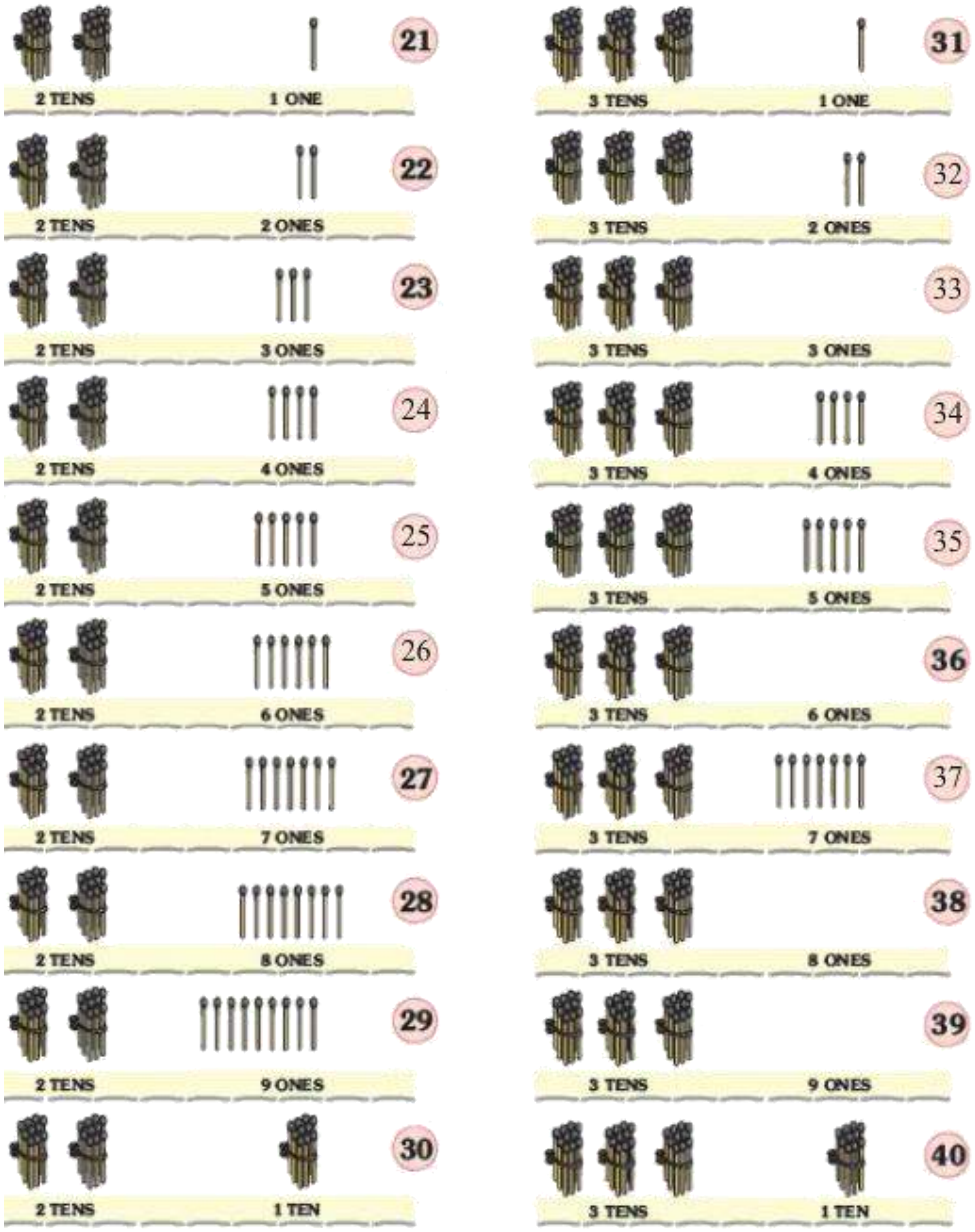

Q6:

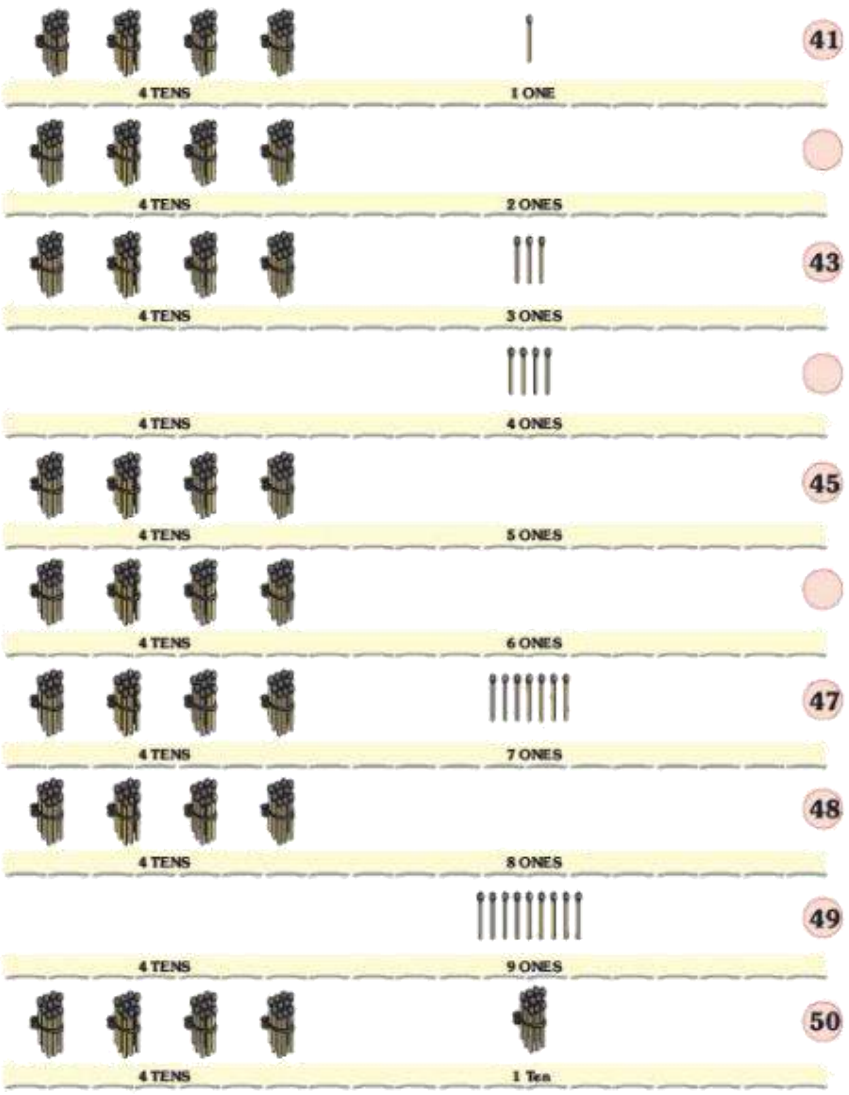

Numbers from 41 to 50

41
4 TENS
1 ONE
4 TENS
2 ONES
43
4 TENS
3 ONES
4 TENS
4 ONES
45
4 TENS
5 ONES
4 TENS
6 ONES
47
4 TENS
7 ONES
48
4 TENS
8 ONES
49
4 TENS
9 ONES
50
4 TENS
1 Ten

Answer:

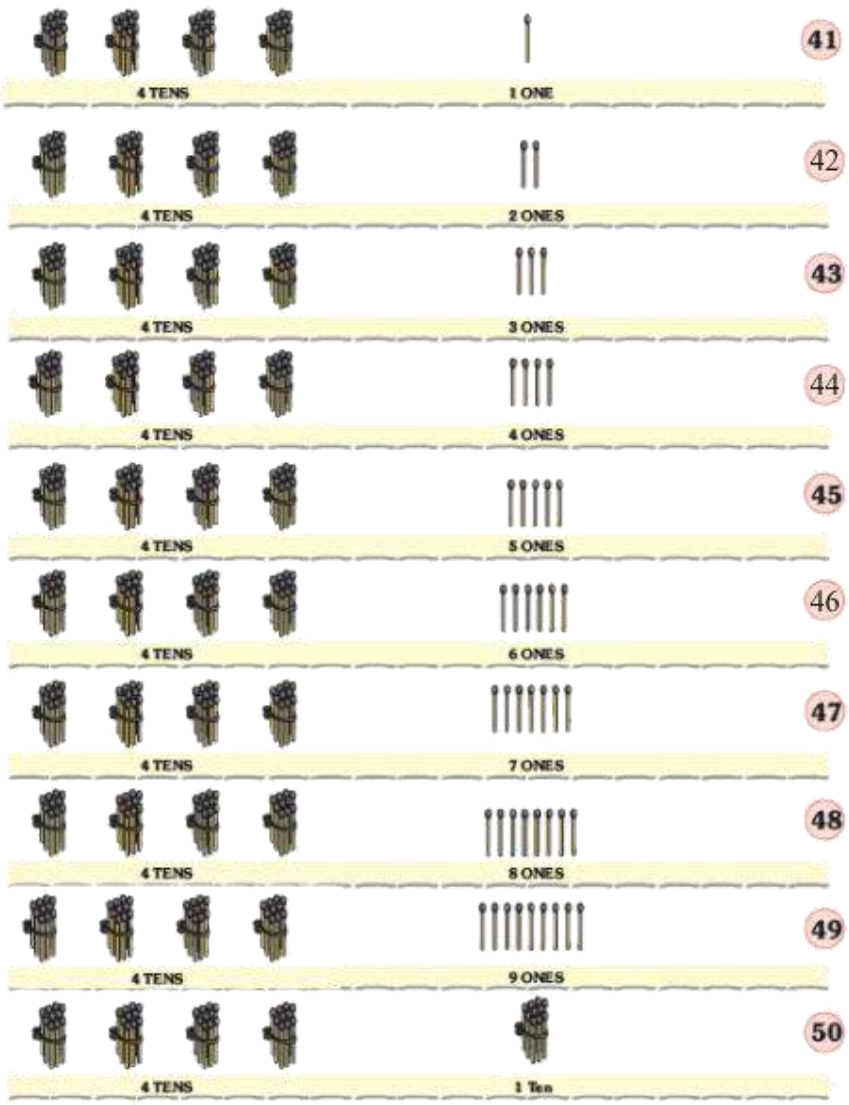

Q7: Write the missing numbers.

1	2	3	4	5	6	7	8	9	10
11		13			16				
	22					27			
							38		
		43						49	

Answer:

1	2	3	4	5	6	7	8	9	10
11	12	13	14	15	16	17	18	19	20
21	22	23	24	25	26	27	28	29	30
31	32	33	34	35	36	37	38	39	40
41	42	43	44	45	46	47	48	49	50