NCERT Solution for Class 1 Mathematics
Chapter 13
How Many

Q1:

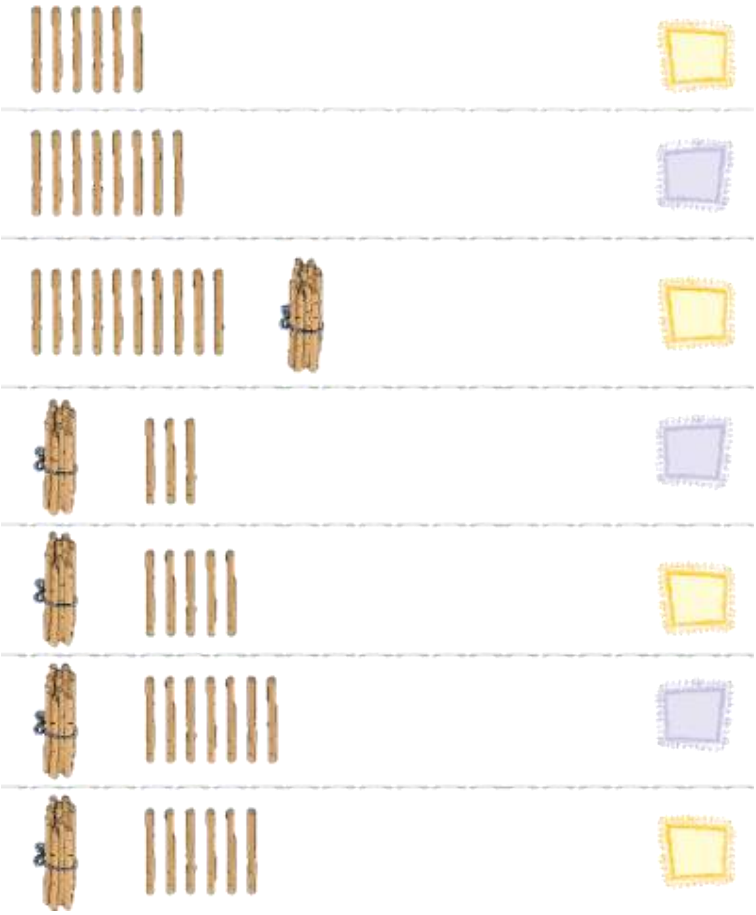

Write the number of sticks.

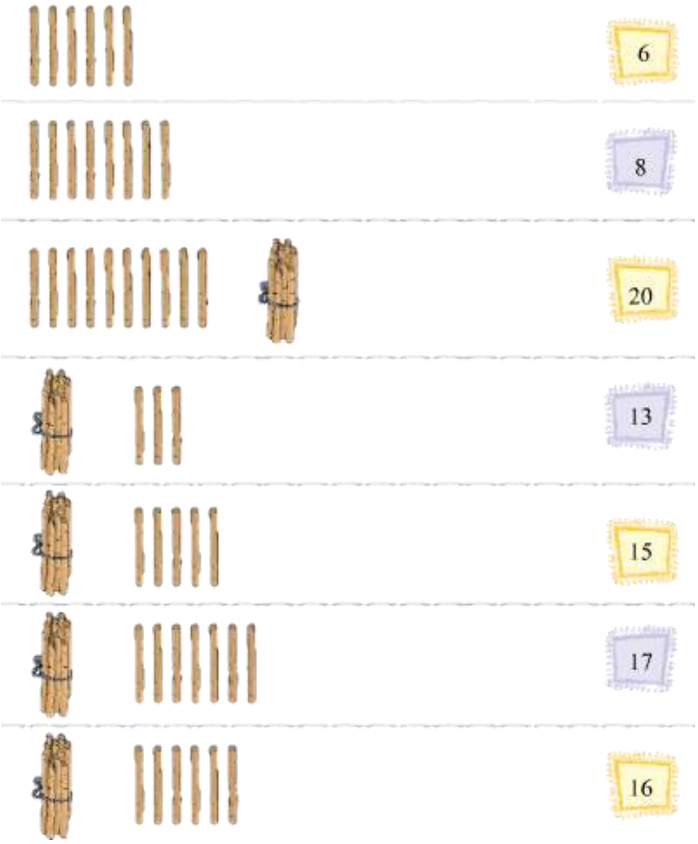

Answer:

Q2:

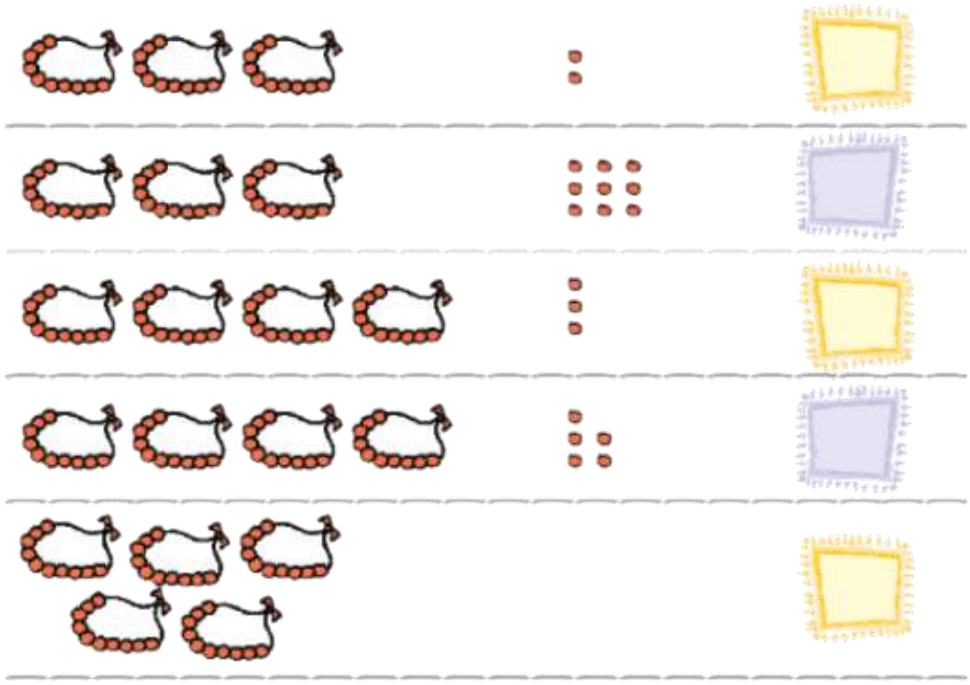

How many beads?

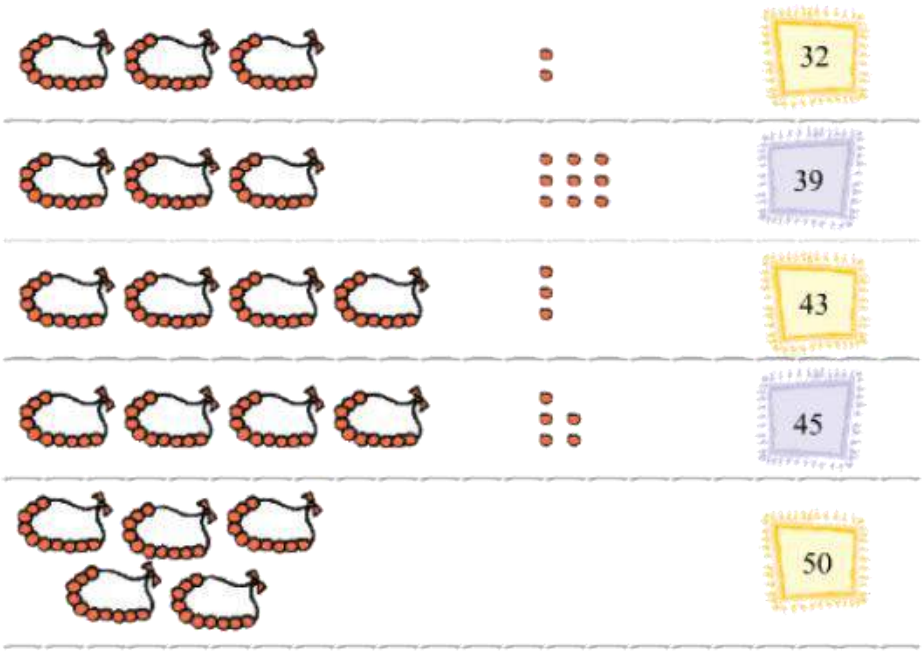

Answer:

Q3:

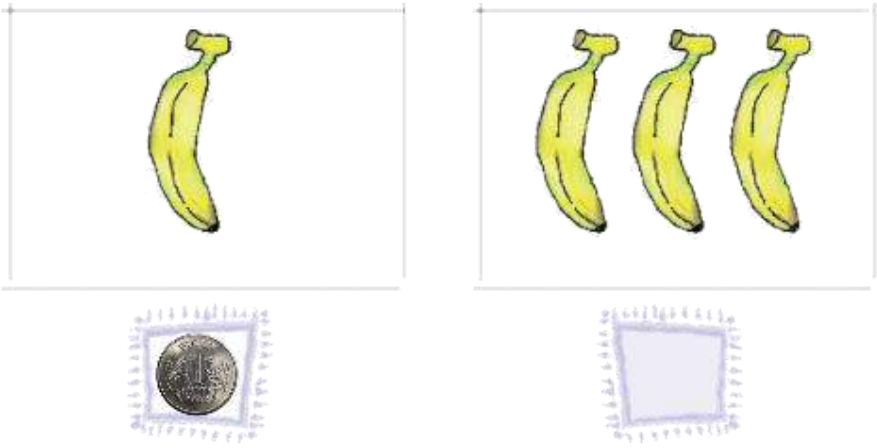

How much will the bananas cost?

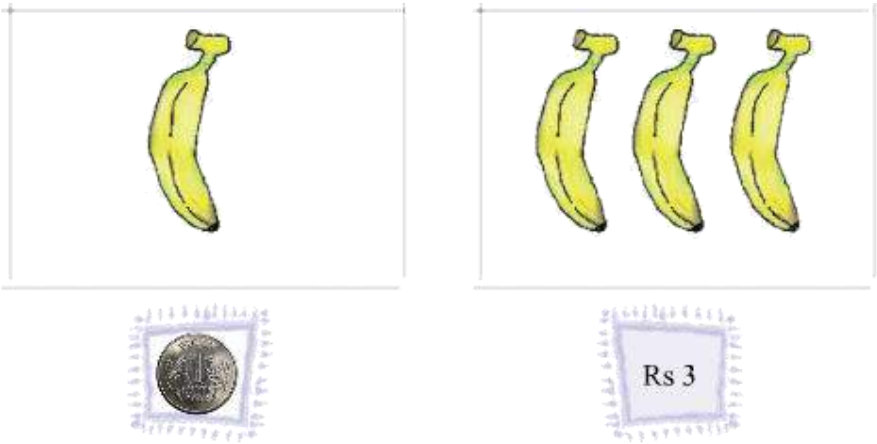

Answer:

Q4:

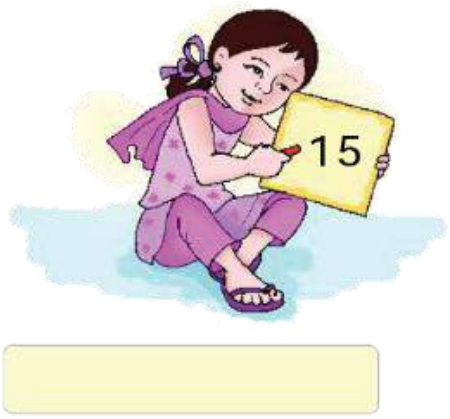

Give number name.

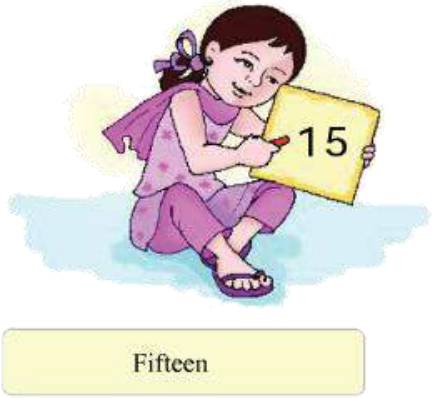

Answer:

Q5:

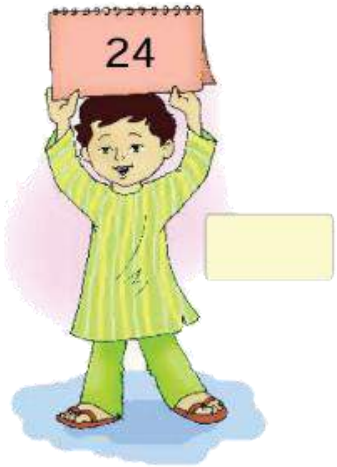

How many tens.

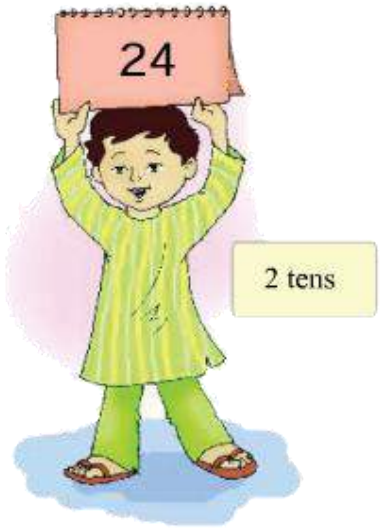

Answer:

Q6:

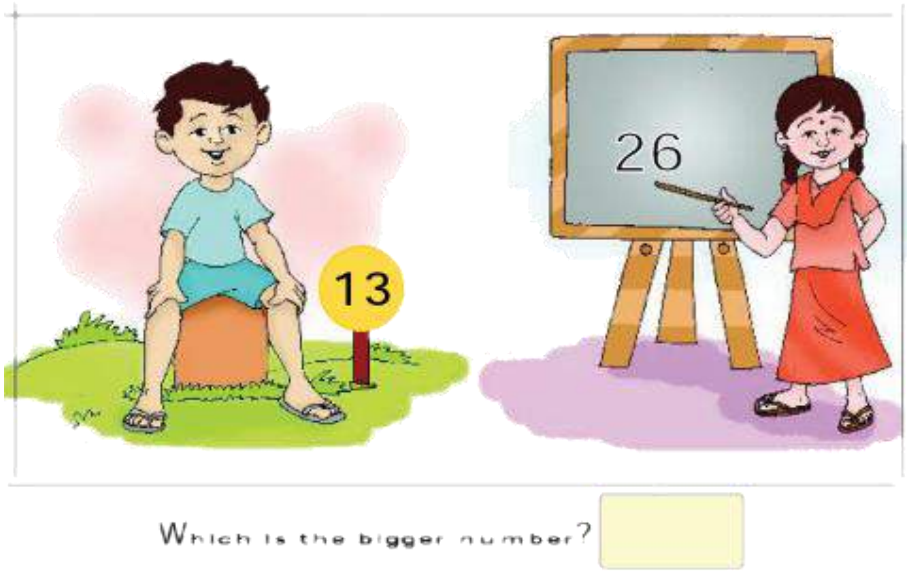

Which is the bigger number?

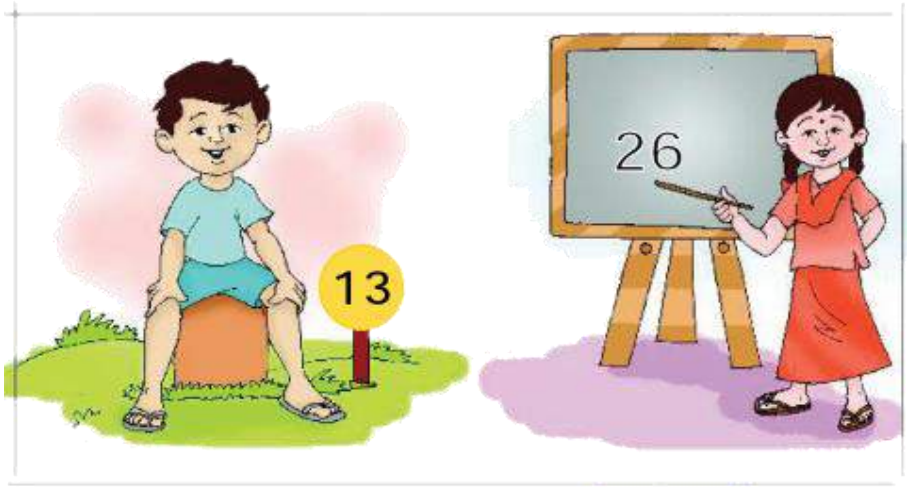

Answer:

Which is the bigger number? 26

The biggest number is **26.**